THE LAIDLAW MEMORIAL SCHOOL AND JUNIOR COLLEGE, KETTI

ENTRANCE EXAMINATION(2022 – 2023)

SUBJECT: MATHEMATICS

CLASS : III (3) **DATE:**

READING TIME: 10 MINUTES **TOTAL MARKS: 25**

WRITING TIME: 1 HR **NO. OF PAGES: 08**

I. Number System: (15)

1.

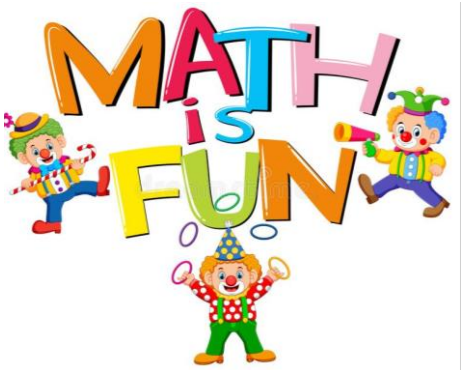

Write the number names for the following numbers:

a) 8 6 2

b) 9 0 5

2.

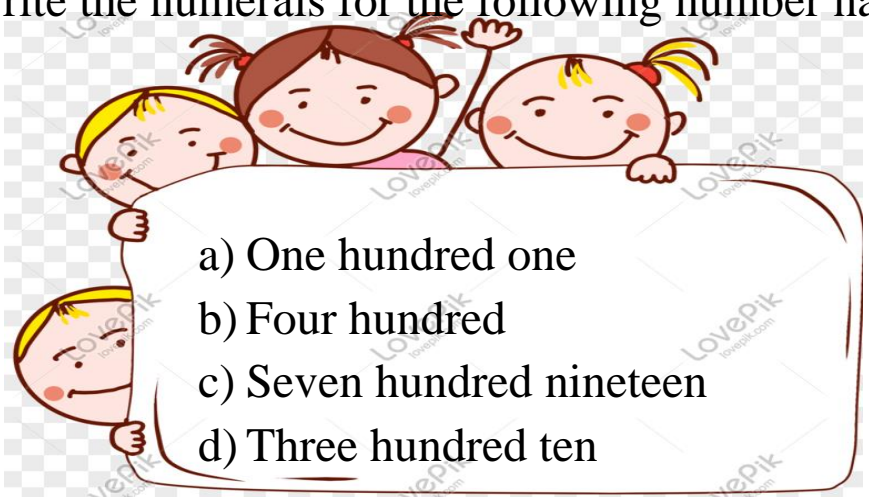

Write the numerals for the following number names:

a) One hundred one
b) Four hundred
c) Seven hundred nineteen
d) Three hundred ten

3.

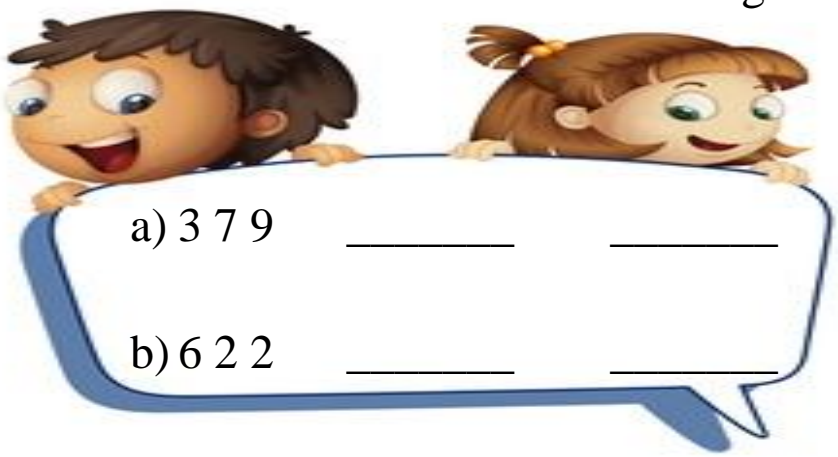

Write the numbers which comes after the given number:

a) 3 7 9 _____ _____

b) 6 2 2 _____ _____

4.

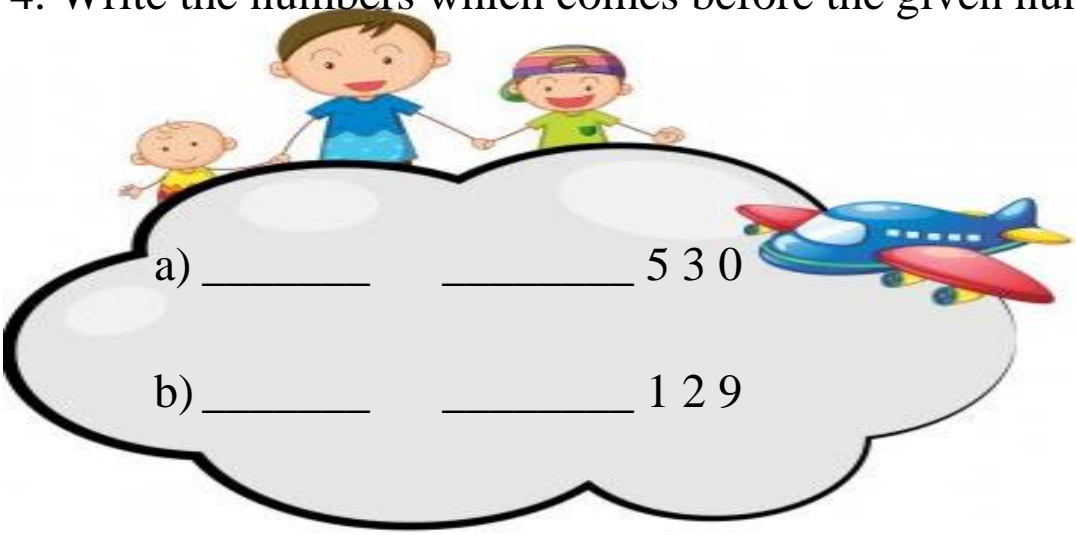

Write the numbers which comes before the given numbers:

a) _____ _____ 5 3 0

b) _____ _____ 1 2 9

5.

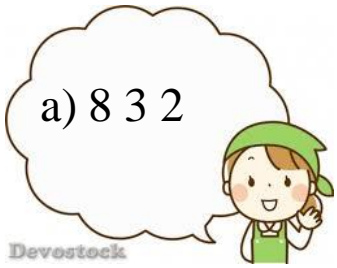

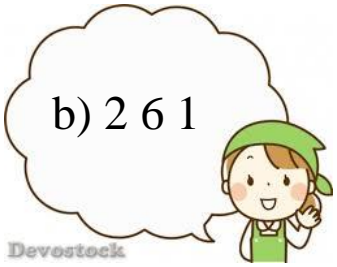

Write in expanded form:

6.

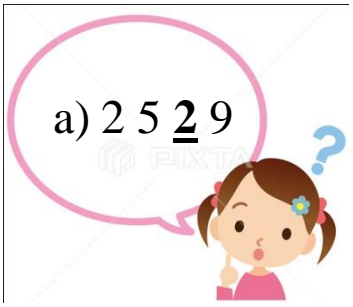

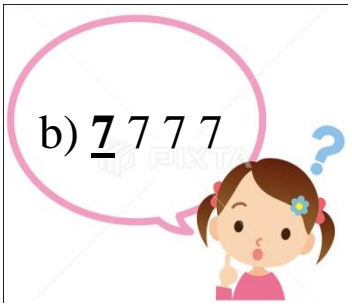

Write the place value and face value of the underlined digits:

7.

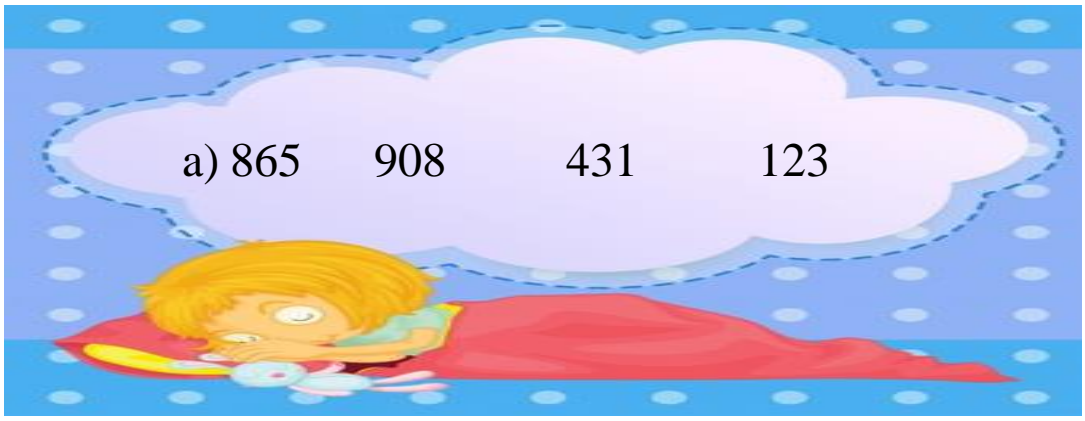

Rewrite the following numbers in ascending order:

8.

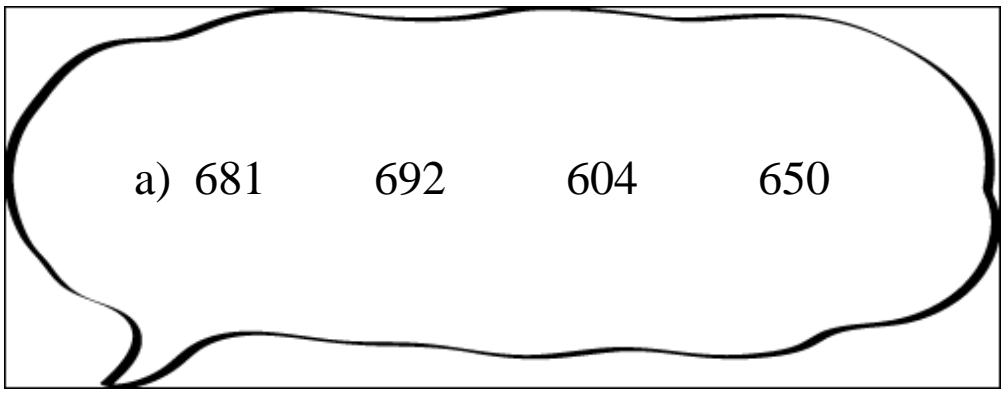

Rewrite the following numbers in descending order:

9.

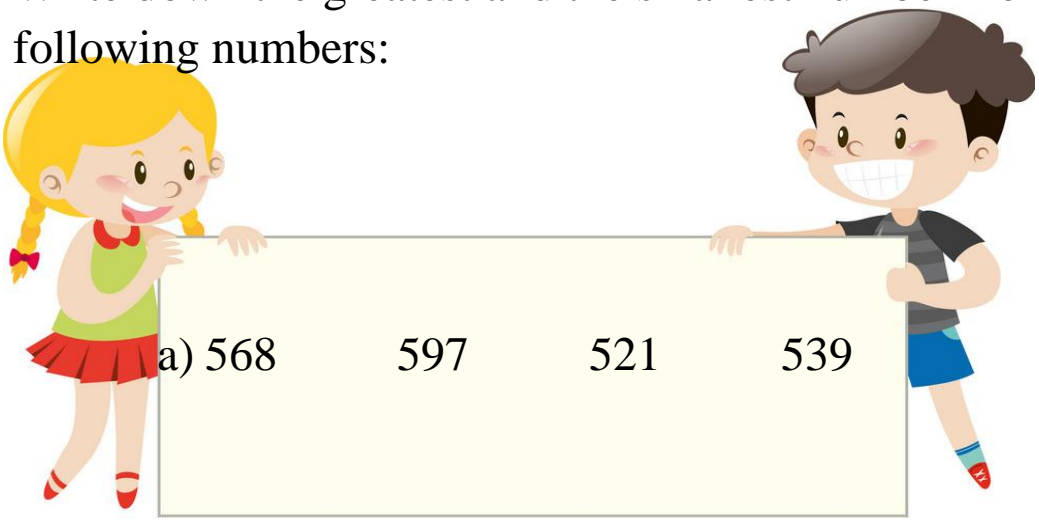

Write down the greatest and the smallest number from the following numbers:

a) 568 597 521 539

II. Addition Sums: (3)

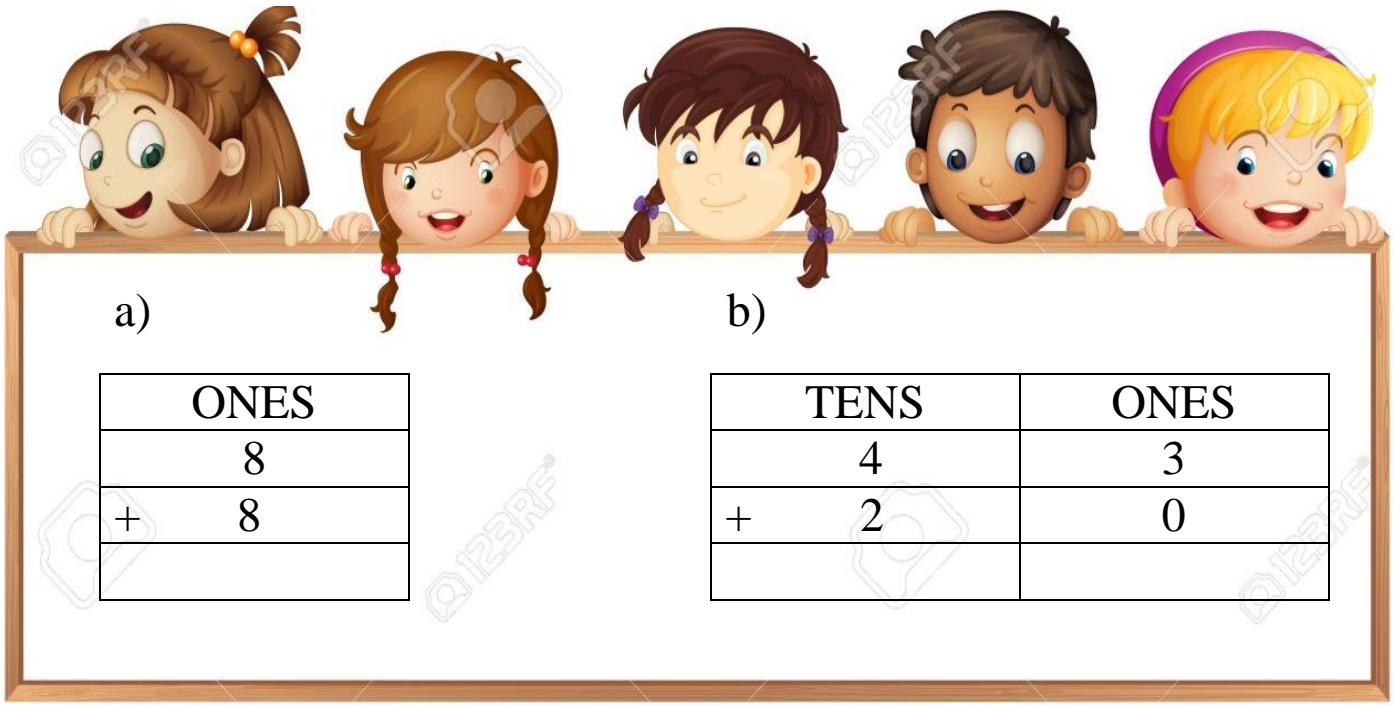

a)

ONES
8
+ 8

b)

TENS	ONES
4	3
+ 2	0

c)

H	T	O
1	6	5
+ 8	2	4

III. Subtraction Sums: (3)

a)

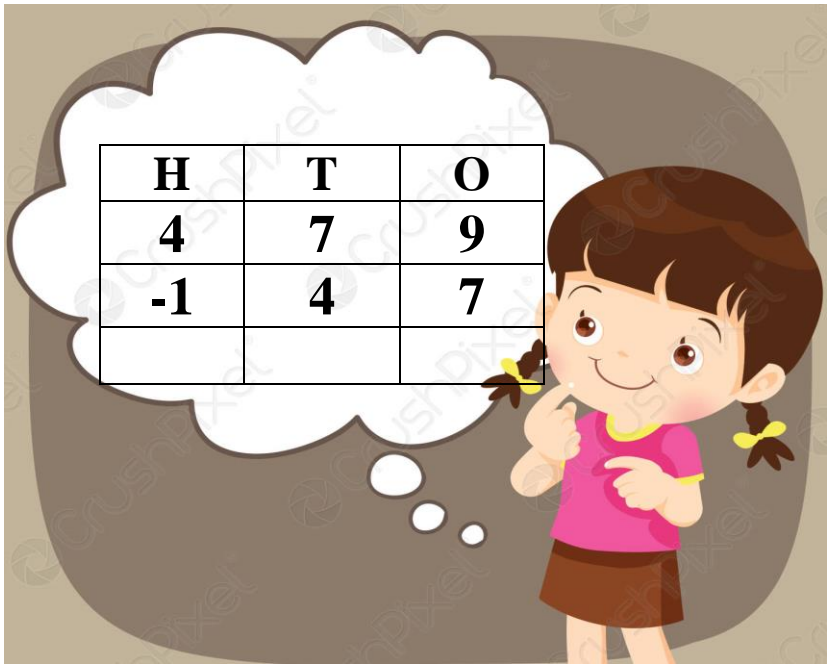

H	T	O
4	**7**	**9**
-1	**4**	**7**

b)

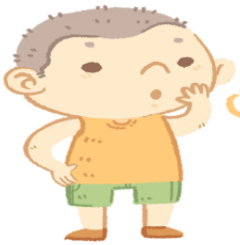

H	T	O
6	2	4
- 3	6	7

IV.

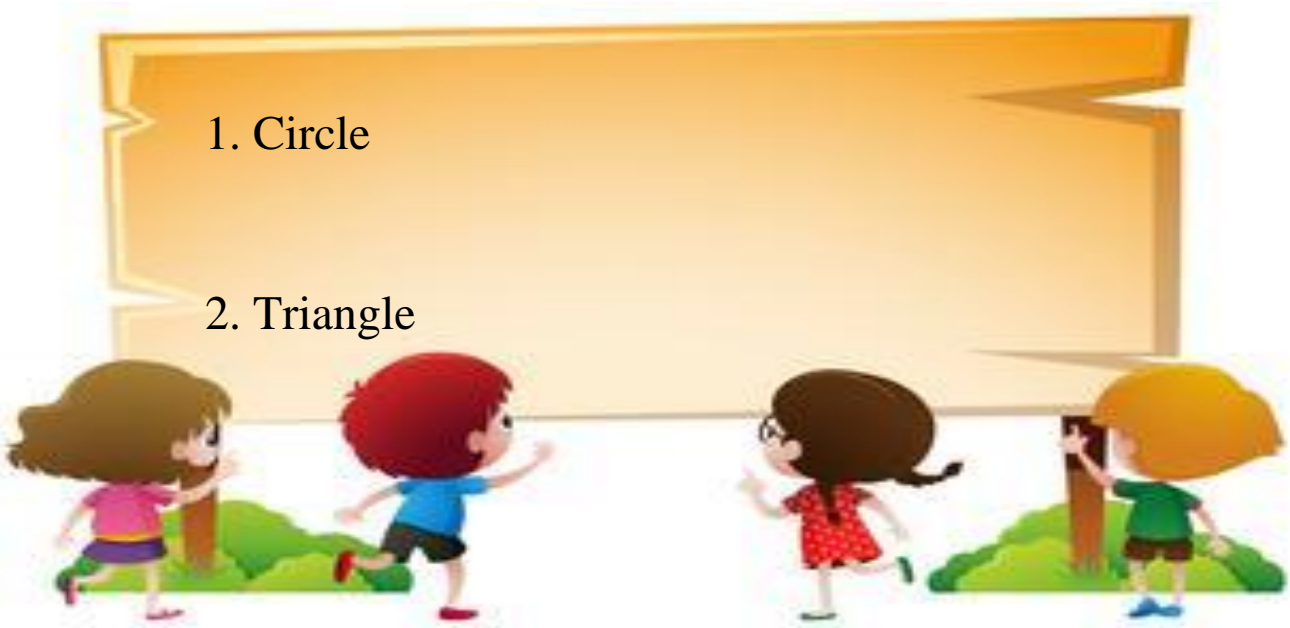

Draw the following shapes: (2)

1. Circle

2. Triangle

V. Time: (2)

Write the time:

a)

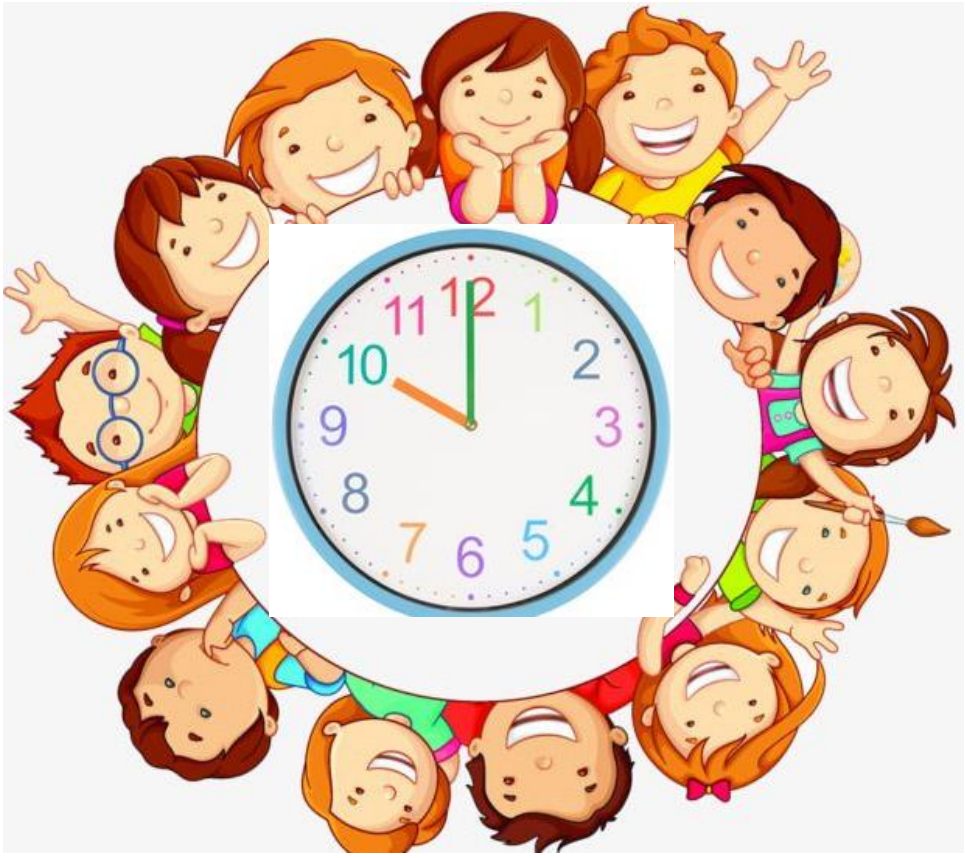

b)

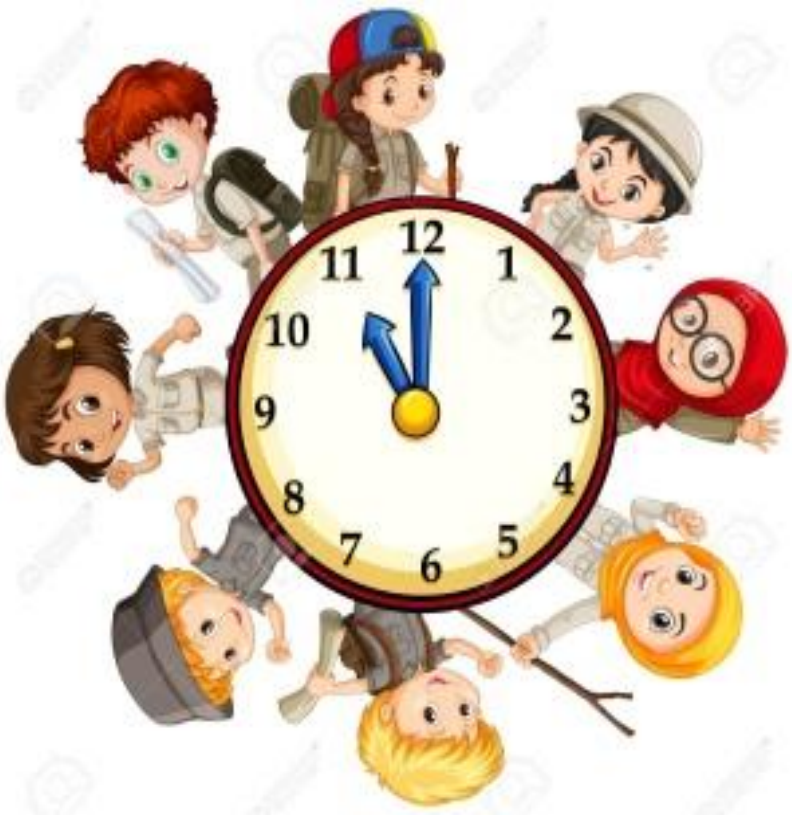
